Name: _____ 5-a-day Higher Plus

**12th June**

Corbettmaths

Which of these values cannot be the cosine of an angle?

–1 3 0.7 –0.04

Shown below is the curve with equation y = f(x).

The curve passes through the points (–4, 0), (–1, 0) and (0, 5)

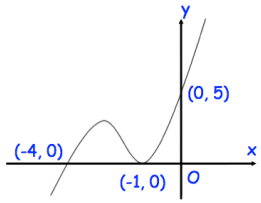


Sketch y = f(x – 1)

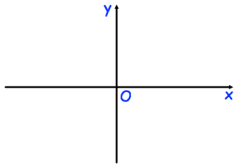


Sketch y = – f(x)

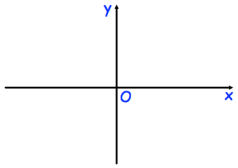


The heights of some sunflowers are represented in a histogram.

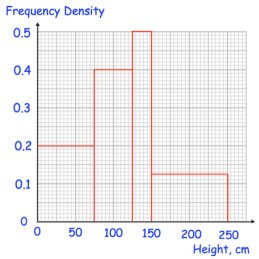


Find an estimate of the interquartile range.



Name: _____ 5-a-day Higher Plus

**12th June**

Corbettmaths

Which of these values cannot be the cosine of an angle?

–1 3 0.7 –0.04

Shown below is the curve with equation y = f(x).

The curve passes through the points (–4, 0), (–1, 0) and (0, 5)

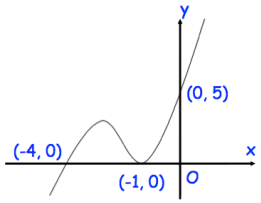


Sketch y = f(x – 1)

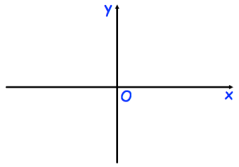


Sketch y = – f(x)

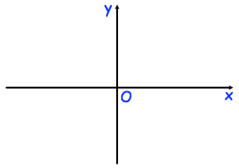


The heights of some sunflowers are represented in a histogram.

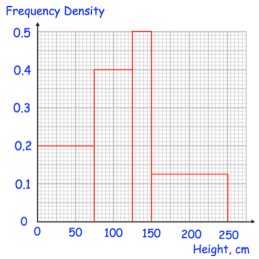


Find an estimate of the interquartile range.

© Corbettmaths 2017 www.corbettmaths.com