Name: _____ 5-a-day Higher Plus

17th June

Corbettmaths

Shown is f(x)

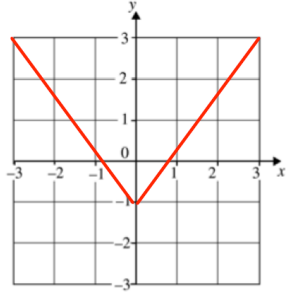

Sketch the function $-f(x)$

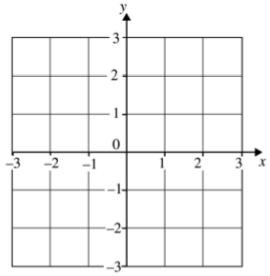

Write 32 in the form 8^n

$$f(x) = \frac{kx+2}{4}$$
$$g(x) = 2x + 5$$

Given $fg(4) = -9.25$

Work out the value of k

Prove the angles in a triangle add up to 180°.

Hint: consider parallel lines.

Name: _____ 5-a-day Higher Plus

17th June

Corbettmaths

Shown is f(x)

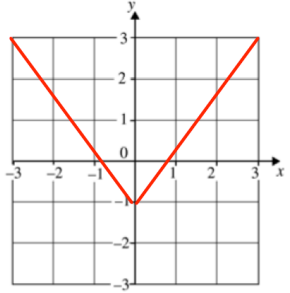

Sketch the function $-f(x)$

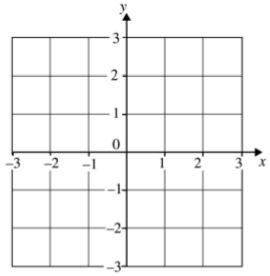

Write 32 in the form 8^n

$$f(x) = \frac{kx+2}{4}$$
$$g(x) = 2x + 5$$

Given $fg(4) = -9.25$

Work out the value of k

Prove the angles in a triangle add up to 180°.

Hint: consider parallel lines.

© Corbettmaths 2017 www.corbettmaths.com