Name: _____ 5-a-day Higher

18th June

Corbettmaths

Solve, giving your answers to one decimal place.

$4x^2 + 4x + 1 = 0$

A plane travels 20 miles West and then 30 miles North. How far, in a direct line, is the plane from its starting point?

Simplify $4\sqrt{3} \times 2\sqrt{3}$

Simplify $\sqrt{48} \div \sqrt{12}$

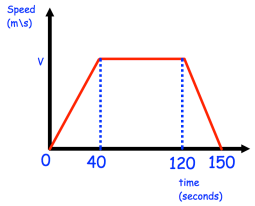

Shown is a speed-time graph.
The total distance travelled is 1.15km

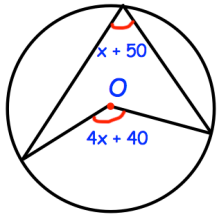

Find V.

Find x

Name: _____ 5-a-day Higher

18th June

Corbettmaths

Solve, giving your answers to one decimal place.

$4x^2 + 4x + 1 = 0$

A plane travels 20 miles West and then 30 miles North. How far, in a direct line, is the plane from its starting point?

Simplify $4\sqrt{3} \times 2\sqrt{3}$

Simplify $\sqrt{48} \div \sqrt{12}$

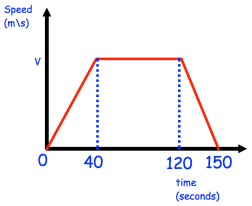

Shown is a speed-time graph.
The total distance travelled is 1.15km

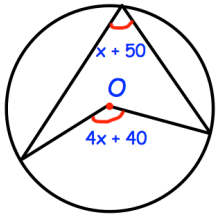

Find V.

Find x