Name: _____ 5-a-day Higher

21st June

Corbettmaths

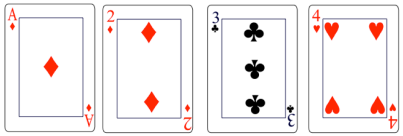

Arrange in descending order

738000 9.4×10^3 20×5^8

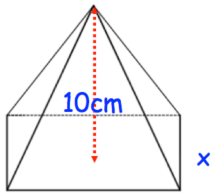

Sophie selects a card at random, then replaces it. She then selects another.

What is the probability she selects two black cards?

Shown is a square-based pyramid with volume 270cm³
Find the length of the side marked x.

Simplify √80

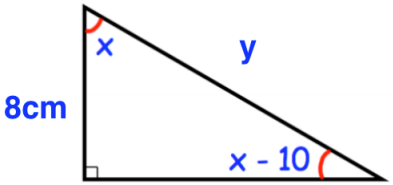

Find y

Name: _____ 5-a-day Higher

21st June

Corbettmaths

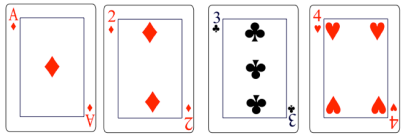

Arrange in descending order

738000 9.4×10^3 20×5^8

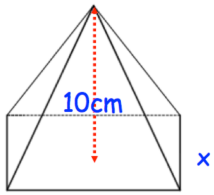

Sophie selects a card at random, then replaces it. She then selects another.

What is the probability she selects two black cards?

Shown is a square-based pyramid with volume 270cm³
Find the length of the side marked x.

Simplify √80

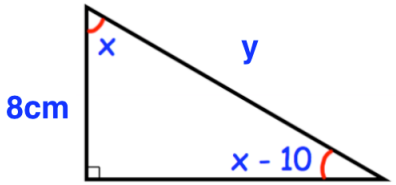

Find y

© Corbettmaths 2017 www.corbettmaths.com