Name: _____ 5-a-day Higher

24th June

Corbettmaths

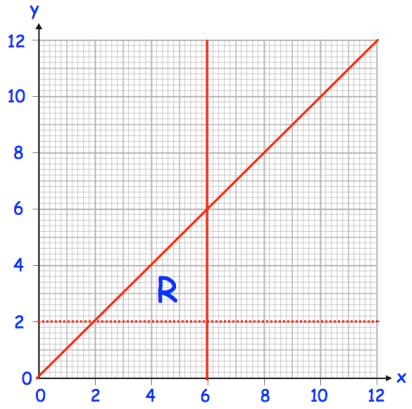

The region labelled R satisfies three inequalities.

State the three inequalities

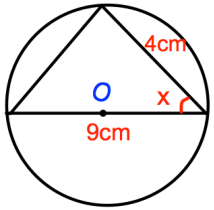

Find x

Find an equation of the line perpendicular to y = 2x - 1 and passing through (2, 4)

Factorise $2x^2 + x - 6$

Factorise $a^4 - b^4$

© Corbettmaths 2016

Name: _____ 5-a-day Higher

24th June

Corbettmaths

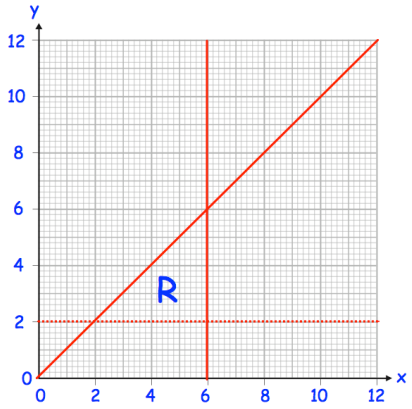

The region labelled R satisfies three inequalities.

State the three inequalities

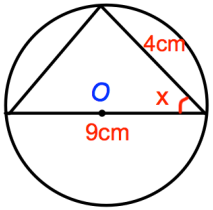

Find x

Find an equation of the line perpendicular to y = 2x - 1 and passing through (2, 4)

Factorise $2x^2 + x - 6$

Factorise $a^4 - b^4$

© Corbettmaths 2016

www.corbettmaths.com