Name: _____ 5-a-day Higher

3rd June

Corbettmaths

$x : y = 2 : 5$

Write down a formula for x in terms of y

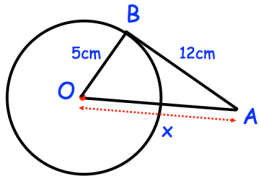

AB is a tangent.
Find x

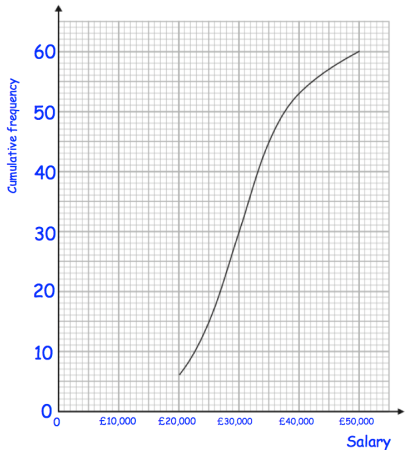

Use the graph to find an estimate of the median

Use the graph to find an estimate of the interquartile range

Work out

$16^{\frac{3}{2}}$

© Corbettmaths 2017

Name: _____ 5-a-day Higher

3rd June

Corbettmaths

$x : y = 2 : 5$

Write down a formula for x in terms of y

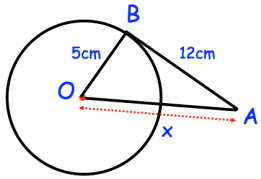

AB is a tangent.
Find x

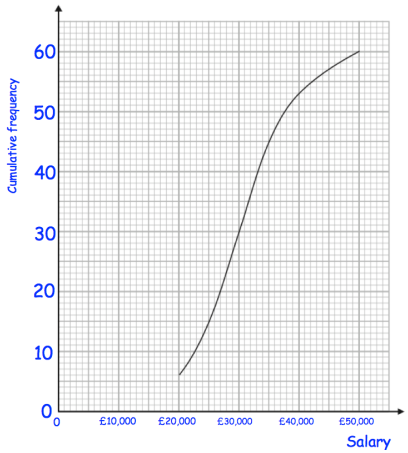

Use the graph to find an estimate of the median

Use the graph to find an estimate of the interquartile range

Work out

$16^{\frac{3}{2}}$

© Corbettmaths 2017

www.corbettmaths.com