Name: _____ 5-a-day Higher

8th June

Corbettmaths

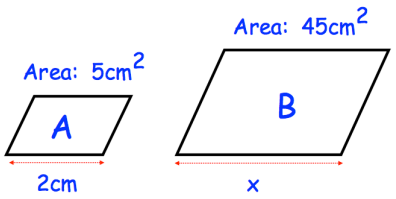

Write down 3 fractions with different denominators that convert to recurring decimals.

Shown are two mathematically similar parallelograms.
Find x.

Simplify

$$(9x^2y^4)^2$$

Simplify fully

$$\frac{x^2 + 4x}{x^2 + 3x - 4}$$

Find the equation of the line passing through (-1, 1) and (3,13)

© Corbettmaths 2017

Name: _____ 5-a-day Higher

8th June

Corbettmaths

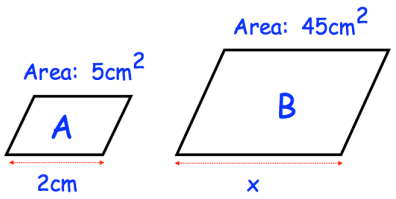

Write down 3 fractions with different denominators that convert to recurring decimals.

Shown are two mathematically similar parallelograms.
Find x.

Simplify

$$(9x^2y^4)^2$$

Simplify fully

$$\frac{x^2 + 4x}{x^2 + 3x - 4}$$

Find the equation of the line passing through (-1, 1) and (3,13)

© Corbettmaths 2017

www.corbettmaths.com