Name: _____ 5-a-day Numeracy

16th June

Corbettmaths

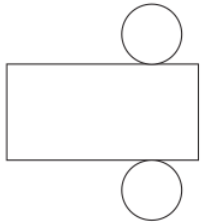

This is the net for which solid?

List the first 5 multiples of eight

List the factors of 16

Here is a number sequence

2, 4, 8, 16, 32, ...

Write down the next number in the sequence

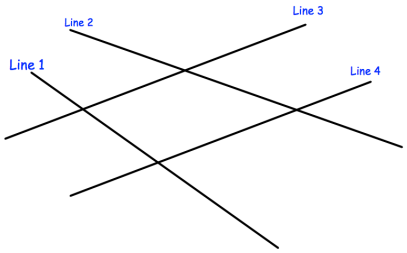

Which two lines are parallel?

Measure the length of Line 1

Name: _____ 5-a-day Numeracy

16th June

Corbettmaths

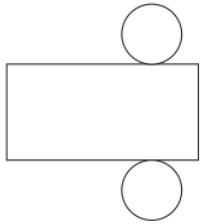

This is the net for which solid?

List the first 5 multiples of eight

List the factors of 16

Here is a number sequence

2, 4, 8, 16, 32, ...

Write down the next number in the sequence

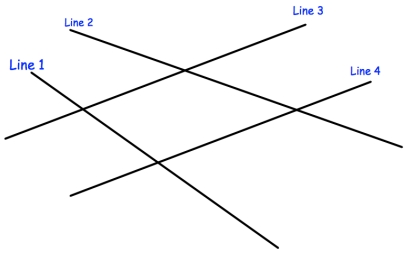

Which two lines are parallel?

Measure the length of Line 1

© Corbettmaths 2015 www.corbettmaths.com