Name: _____ 5-a-day Numeracy

**21st June**

Corbettmaths

| | |
|---|---|
| £3 x number of miles<br><br>The formula above shows how to work out the cost of a taxi journey. | Work out the cost of an 8 mile journey |
| Work out the cost of a 27 mile journey | A journey costs £54.<br>Work out how far it was. |
| Write 0.06 in words. | |
| 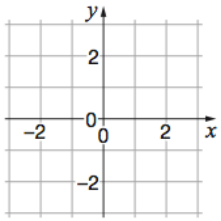 | Plot the coordinate (1, -2) |
| 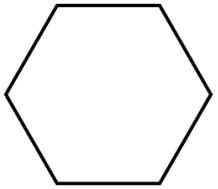 | Shown is a regular hexagon.<br><br>On the diagram draw in all the lines of symmetry |

© Corbettmaths 2015



Name: _____ 5-a-day Numeracy

**21st June**

Corbettmaths

| | |
|---|---|
| £3 x number of miles<br><br>The formula above shows how to work out the cost of a taxi journey. | Work out the cost of an 8 mile journey |
| Work out the cost of a 27 mile journey | A journey costs £54.<br>Work out how far it was. |
| Write 0.06 in words. | |
| 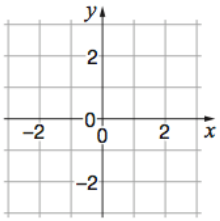 | Plot the coordinate (1, -2) |
| 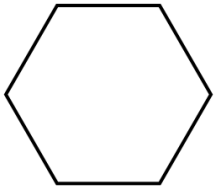 | Shown is a regular hexagon.<br><br>On the diagram draw in all the lines of symmetry |

© Corbettmaths 2015

www.corbettmaths.com