Name: _____ 5-a-day Numeracy

27th June

Corbettmaths

25000 ÷ 100	8 ÷ 10
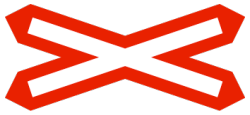	How many lines of symmetry does the sign have?
Aaron has been asked to draw a 150° angle. Explain what he has done wrong.	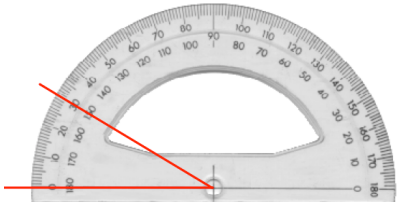
15 24 28 33 Which number is the odd one out? why?	
There are 800 fans at a rugby match between Armagh and Malone. 30% of the fans support Malone. How many fans support Malone?	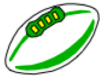

© Corbettmaths 2015

Name: _____ 5-a-day Numeracy

27th June

Corbettmaths

25000 ÷ 100	8 ÷ 10
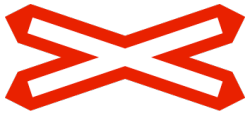	How many lines of symmetry does the sign have?
Aaron has been asked to draw a 150° angle. Explain what he has done wrong.	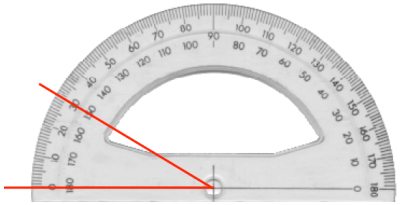
15 24 28 33 Which number is the odd one out? why?	
There are 800 fans at a rugby match between Armagh and Malone. 30% of the fans support Malone. How many fans support Malone?	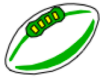

© Corbettmaths 2015

www.corbettmaths.com