Name: _____ 5-a-day Foundation Plus

**26th March**

Corbettmaths

Write down the reciprocal of 3

Write down the reciprocal of 1

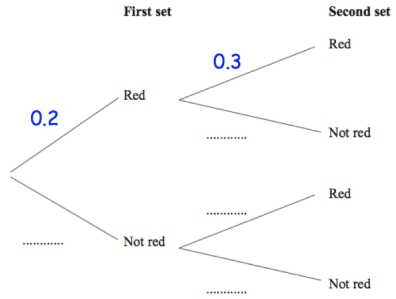


There are two sets of traffic lights on John's route to Swindon.

Work out the probability both sets of traffic lights will be green.

Work out the probability that exactly one set of traffic lights will be green.

A salesman sells 140 cars in 2009.
He sells 189 cars in 2010.

Work out the percentage increase.

Convert 5km/h into m/s.

© Corbettmaths 2015



Name: _____ 5-a-day Foundation Plus

**26th March**

Corbettmaths

Write down the reciprocal of 3

Write down the reciprocal of 1

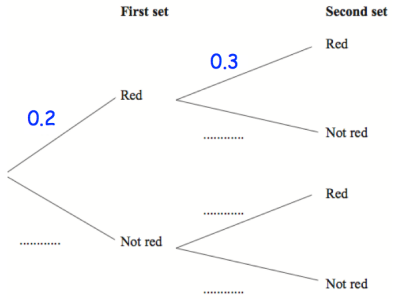


There are two sets of traffic lights on John's route to Swindon.

Work out the probability both sets of traffic lights will be green.

Work out the probability that exactly one set of traffic lights will be green.

A salesman sells 140 cars in 2009.
He sells 189 cars in 2010.

Work out the percentage increase.

Convert 5km/h into m/s.

© Corbettmaths 2015

www.corbettmaths.com