Name: _____ 5-a-day Foundation Plus

8th March

Corbettmaths

Factorise

$m^2 - 2m - 63$

Factorise

$m^2 - 81$

Write 3958234 correct to one significant figure.

Write 0.05491 correct to two significant figures.

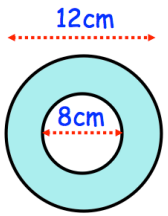

Find the area of the blue shape.

The pie chart shows the holiday destinations of 60 people.

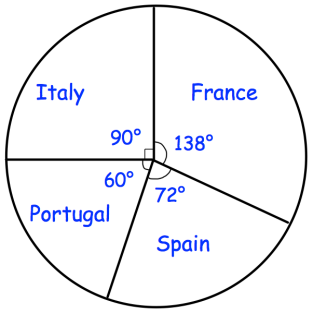

Draw a bar chart to represent this information.

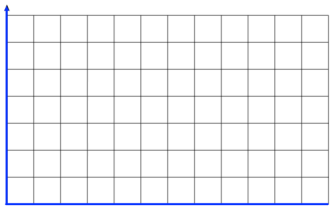

Name: _____ 5-a-day Foundation Plus

8th March

Corbettmaths

Factorise

$m^2 - 2m - 63$

Factorise

$m^2 - 81$

Write 3958234 correct to one significant figure.

Write 0.05491 correct to two significant figures.

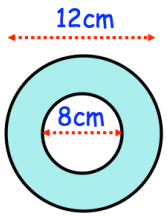

Find the area of the blue shape.

The pie chart shows the holiday destinations of 60 people.

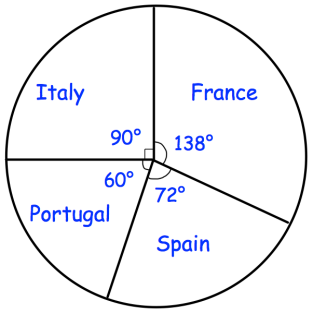

Draw a bar chart to represent this information.

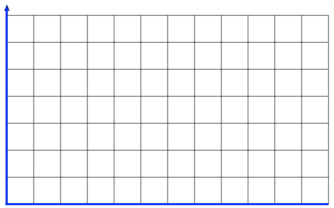