Name: _____ 5-a-day Foundation

12th March

Corbettmaths

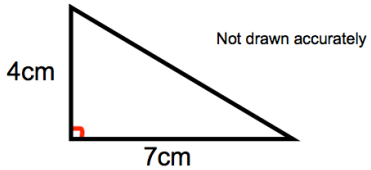

Work out the area of this triangle

Given 26 x 142 = 3692

What is 260 x 142?

What is 26 x 1.42?

Calculate 10^3

Calculate 20^3

A bus holds 32 passengers.

150 people want to go on a bus trip.

How many buses are needed?

How many empty seats will there be?

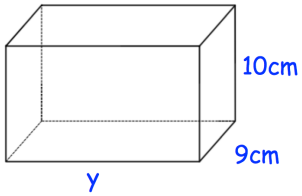

The volume of the cuboid is 2700cm³.
Find y.

© Corbettmaths 2015

Name: _____ 5-a-day Foundation

12th March

Corbettmaths

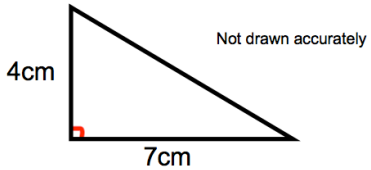

Work out the area of this triangle

Given 26 x 142 = 3692

What is 260 x 142?

What is 26 x 1.42?

Calculate 10^3

Calculate 20^3

A bus holds 32 passengers.

150 people want to go on a bus trip.

How many buses are needed?

How many empty seats will there be?

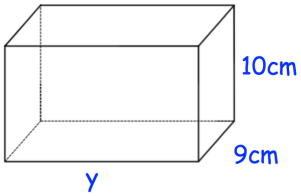

The volume of the cuboid is 2700cm³.
Find y.

© Corbettmaths 2015

www.corbettmaths.com