Name: _____ 5-a-day Foundation

26th March

Corbettmaths

Write as a top heavy fraction $3\frac{3}{5}$	Write as a mixed number $\frac{63}{5}$
Convert 9 centimetres into millimetres	Convert 2 kilometres into centimetres
A machine takes 45 seconds to fill and seal a bottle of water. How many bottles can it fill and seal in 10 minutes?	
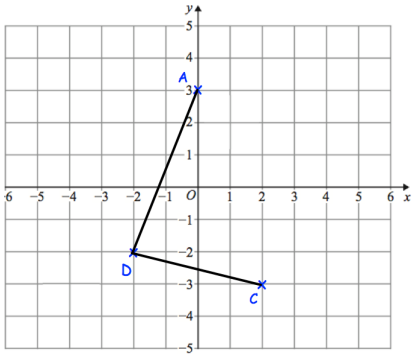	Write down the coordinates of A. ABCD is a parallelogram. Complete the parallelogram and write down the coordinates of B.

© Corbettmaths 2015

Name: _____ 5-a-day Foundation

26th March

Corbettmaths

Write as a top heavy fraction $3\frac{3}{5}$	Write as a mixed number $\frac{63}{5}$
Convert 9 centimetres into millimetres	Convert 2 kilometres into centimetres
A machine takes 45 seconds to fill and seal a bottle of water. How many bottles can it fill and seal in 10 minutes?	
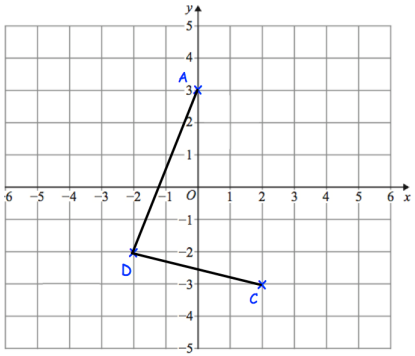	Write down the coordinates of A. ABCD is a parallelogram. Complete the parallelogram and write down the coordinates of B.

© Corbettmaths 2015 www.corbettmaths.com