Name: _____ 5-a-day Higher Plus

21st March

Corbettmaths

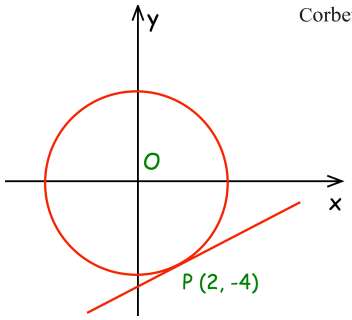

Here is a circle, centre O, and the tangent to the circle at the point (2, –4).

Find the equation of the tangent at the point P.

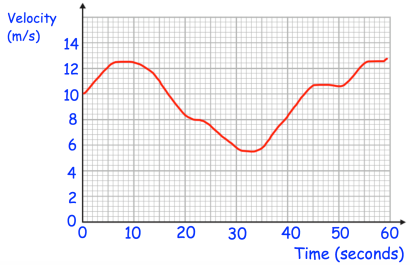

m is an integer

Solve

$m^2 + 5m - 36 < 0$

Here is a velocity time graph for the first 60 seconds of a journey.

Calculate an estimate for the acceleration after 40 seconds

Calculate an estimate for the total distance travelled in the 60 seconds.

Name: _____ 5-a-day Higher Plus

21st March

Corbettmaths

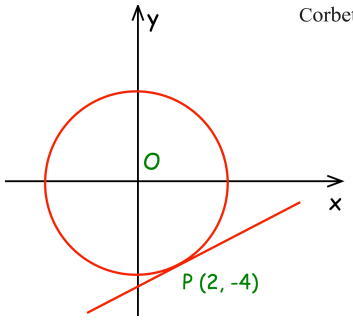

Here is a circle, centre O, and the tangent to the circle at the point (2, –4).

Find the equation of the tangent at the point P.

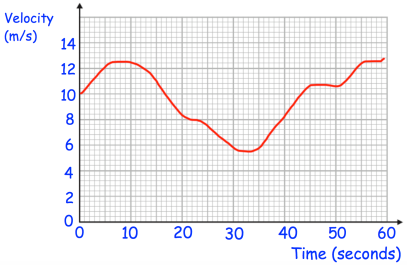

m is an integer

Solve

$m^2 + 5m - 36 < 0$

Here is a velocity time graph for the first 60 seconds of a journey.

Calculate an estimate for the acceleration after 40 seconds

Calculate an estimate for the total distance travelled in the 60 seconds.

© Corbettmaths 2017 www.corbettmaths.com