Name: _____ 5-a-day Higher Plus

22nd March

Corbettmaths

Prove the product of two even numbers is always even

Given

$$f(x) = \frac{4x+1}{7}$$

find

$$f^{-1}(x)$$

Shown is y = f(x)

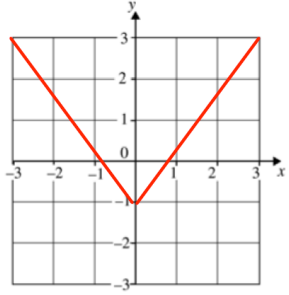

Sketch the function y = –f(x)

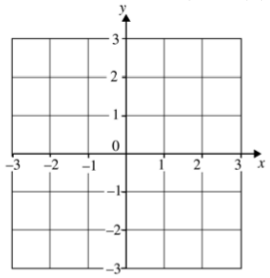

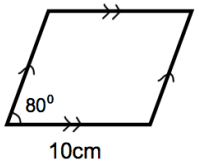

Shown is a rhombus

Calculate its area

Name: _____ 5-a-day Higher Plus

22nd March

Corbettmaths

Prove the product of two even numbers is always even

Given

$$f(x) = \frac{4x+1}{7}$$

find

$$f^{-1}(x)$$

Shown is y = f(x)

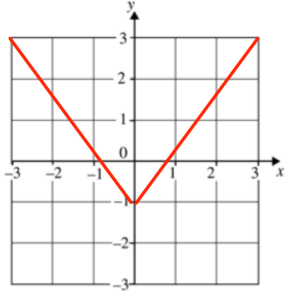

Sketch the function y = –f(x)

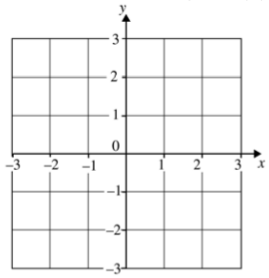

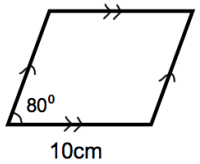

Shown is a rhombus

Calculate its area

© Corbettmaths 2017 www.corbettmaths.com