Name: _____ 5-a-day Higher Plus

27th March

Corbettmaths

Given

$f(x) = x + 3$

$g(x) = x^2$

find

$gf(x)$

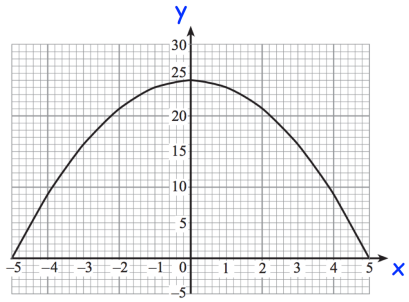

Calculate an estimate of the gradient of the curve at the x = 3

Find an estimate of the area between the curve and the x-axis between x = 0 and x = 5

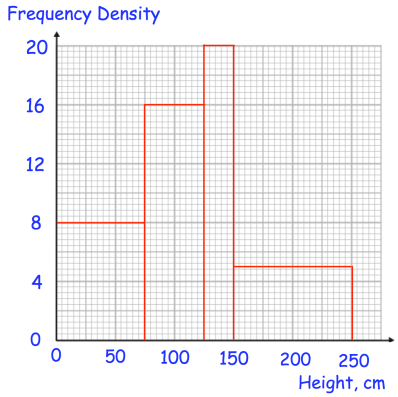

Find an estimate of the median

Two sunflowers are selected at random. Calculate the probability that both sunflowers have a height greater than 2m.

© Corbettmaths 2017

Name: _____ 5-a-day Higher Plus

27th March

Corbettmaths

Given

$f(x) = x + 3$

$g(x) = x^2$

find

$gf(x)$

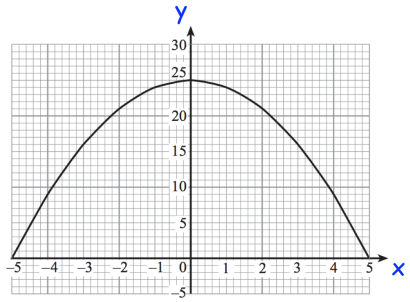

Calculate an estimate of the gradient of the curve at the x = 3

Find an estimate of the area between the curve and the x-axis between x = 0 and x = 5

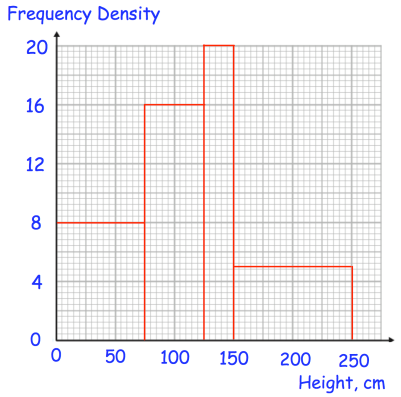

Find an estimate of the median

Two sunflowers are selected at random. Calculate the probability that both sunflowers have a height greater than 2m.

© Corbettmaths 2017

www.corbettmaths.com