Name: _____ 5-a-day Higher Plus

8th March

Corbettmaths

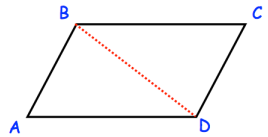

Rationalise the denominator of

$$\frac{3}{\sqrt{6}}$$

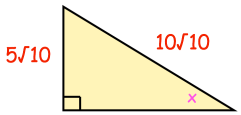

ABCD is a parallelogram
Prove triangles ABD and BCD are congruent.

Find x

Sketch y = 2 + sin x

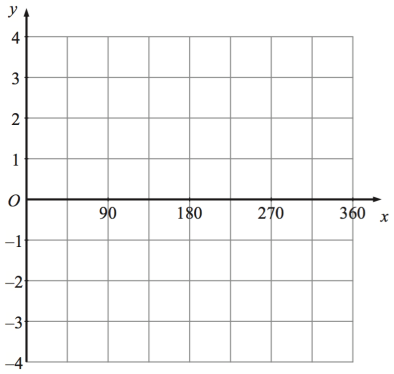

Sketch y = 3 – cos x

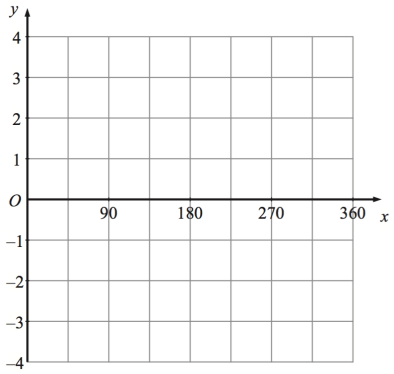

© Corbettmaths 2017

Name: _____ 5-a-day Higher Plus

8th March

Corbettmaths

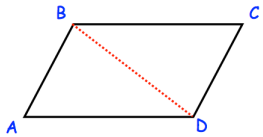

Rationalise the denominator of

$$\frac{3}{\sqrt{6}}$$

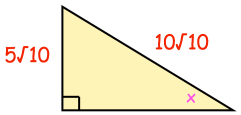

ABCD is a parallelogram
Prove triangles ABD and BCD are congruent.

Find x

Sketch y = 2 + sin x

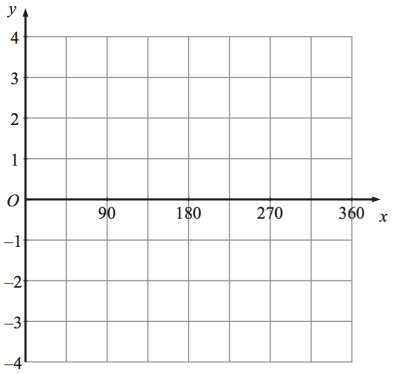

Sketch y = 3 – cos x

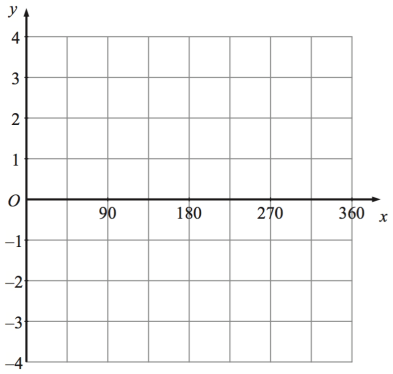

© Corbettmaths 2017

www.corbettmaths.com