Name: _____ 5-a-day Higher

24th March

Corbettmaths

Simplify $\sqrt{200}$

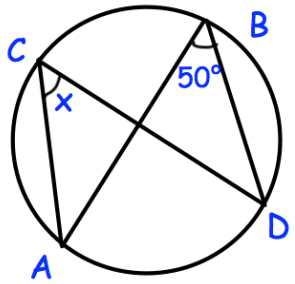

Find angle ACD

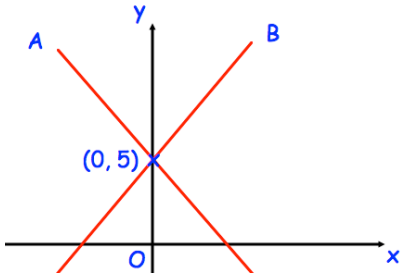

The lines A and B are perpendicular.
Both lines pass through the point (0, 5)
The gradient of line A is –¾

Work out the gradient of line B.

Write down the equation of line B

© Corbettmaths 2016

Name: _____ 5-a-day Higher

24th March

Corbettmaths

Simplify $\sqrt{200}$

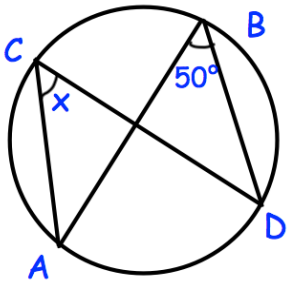

Find angle ACD

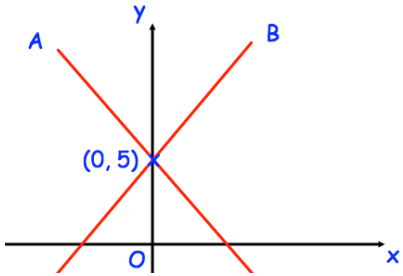

The lines A and B are perpendicular.
Both lines pass through the point (0, 5)
The gradient of line A is –¾

Work out the gradient of line B.

Write down the equation of line B

© Corbettmaths 2016

www.corbettmaths.com