Name: _____ 5-a-day Higher

3rd March

Corbettmaths

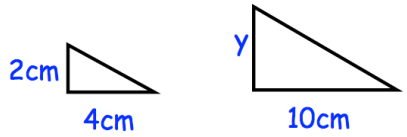

Simplify

$$\frac{6a^3b \times 4ab^5}{8ab^2}$$

These triangles are similar

Calculate y

Write 0.56666666... as a fraction

Solve $w^2 + 2w = 8$

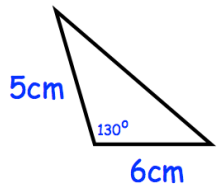

Calculate the area

Name: _____ 5-a-day Higher

3rd March

Corbettmaths

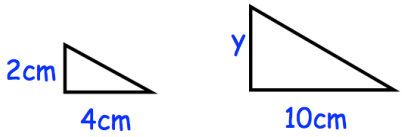

Simplify

$$\frac{6a^3b \times 4ab^5}{8ab^2}$$

These triangles are similar

Calculate y

Write 0.56666666... as a fraction

Solve $w^2 + 2w = 8$

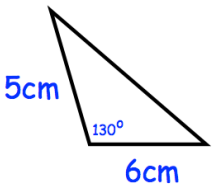

Calculate the area

© Corbettmaths 2016 www.corbettmaths.com