Name: _____ 5-a-day Numeracy

28th March

Corbettmaths

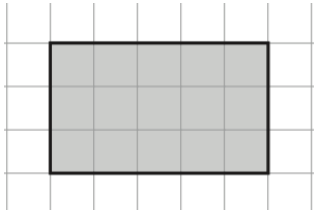

Work out the area

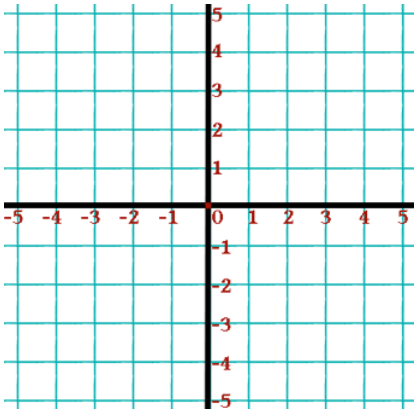

Work out the perimeter

Plot these coordinates

A(-2, 1)
B(4, 1)
C(4, -3)

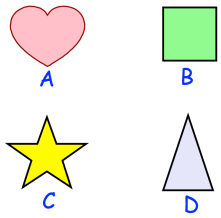

Name the shape ABC

Which shape has 4 lines of symmetry

Which shapes have 1 line of symmetry

Which shape has 5 lines of symmetry

© Corbettmaths 2015 www.corbettmaths.com

Name: _____ 5-a-day Numeracy

28th March

Corbettmaths

Work out the area

Work out the perimeter

Plot these coordinates

A(-2, 1)
B(4, 1)
C(4, -3)

Name the shape ABC

Which shape has 4 lines of symmetry

Which shapes have 1 line of symmetry

Which shape has 5 lines of symmetry

© Corbettmaths 2015 www.corbettmaths.com