Name: _____ 5-a-day Foundation

27th May

Corbettmaths

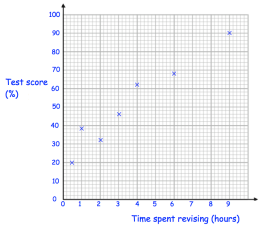

What type of correlation is shown?

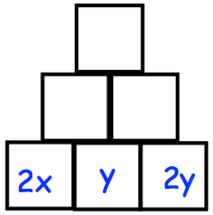

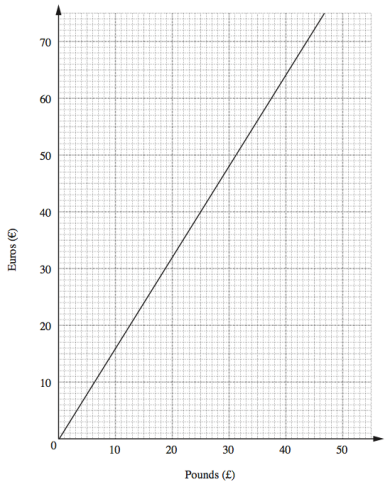

The expression in each block is found by adding the two blocks directly beneath it.

Find the missing expressions.

Convert £40 into Euros

Which is worth more £20 or €30

Estimate 29.1 x 5.9

Name: _____ 5-a-day Foundation

27th May

Corbettmaths

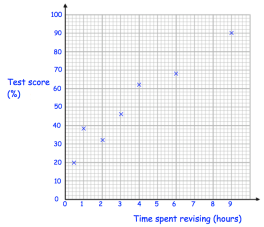

What type of correlation is shown?

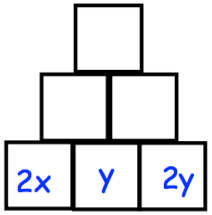

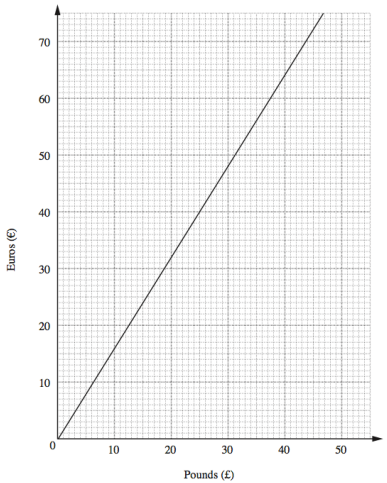

The expression in each block is found by adding the two blocks directly beneath it.

Find the missing expressions.

Convert £40 into Euros

Which is worth more £20 or €30

Estimate 29.1 x 5.9

© Corbettmaths 2015 www.corbettmaths.com