Name: _____ 5-a-day Higher

17th May

Corbettmaths

Write as a single power of 4. $(4^5 \times 4^3)^4$	
What is 0.045 as a fraction of 0.03?	
The first three terms of a geometric sequence are: 3, $6\sqrt{2}$, 24	Work out the fourth term.
Calculate the distance between (0, 2) and (10, 5)	
Find the area of triangle XYZ	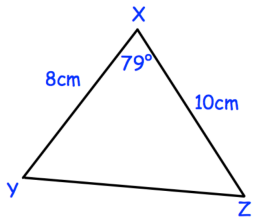

Name: _____ 5-a-day Higher

17th May

Corbettmaths

Write as a single power of 4. $(4^5 \times 4^3)^4$	
What is 0.045 as a fraction of 0.03?	
The first three terms of a geometric sequence are: 3, $6\sqrt{2}$, 24	Work out the fourth term.
Calculate the distance between (0, 2) and (10, 5)	
Find the area of triangle XYZ	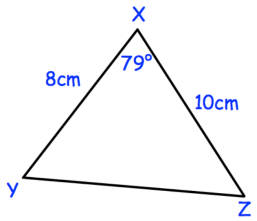

© Corbettmaths 2016 www.corbettmaths.com