Name: _____ 5-a-day Higher

28th May

Corbettmaths

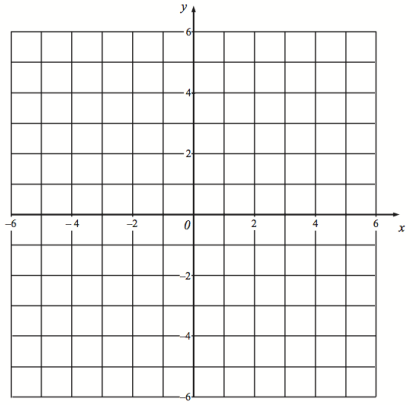

Dara writes down a 4 digit even number.
The first digit is 7
The third digit is prime

How many possible numbers are there?

On the grid, label the region that satisfies all three of these inequalities

$x < 3$ $y > -3$ $y < 2x$

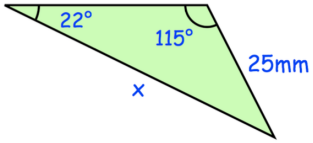

Find x

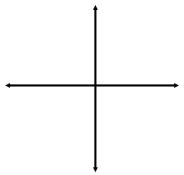

Sketch $y = \frac{1}{x}$ where $x \neq 0$

Name: _____ 5-a-day Higher

28th May

Corbettmaths

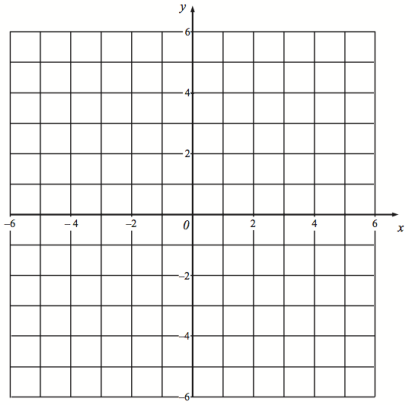

Dara writes down a 4 digit even number.
The first digit is 7
The third digit is prime

How many possible numbers are there?

On the grid, label the region that satisfies all three of these inequalities

$x < 3$ $y > -3$ $y < 2x$

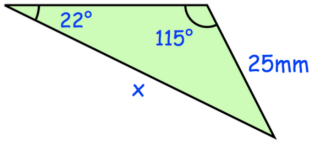

Find x

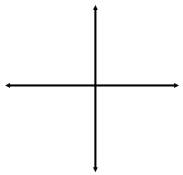

Sketch $y = \frac{1}{x}$ where $x \neq 0$

© Corbettmaths 2017 www.corbettmaths.com