Name: _____ 5-a-day Higher

3rd May

Corbettmaths

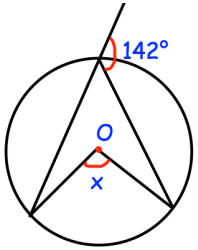

Find x

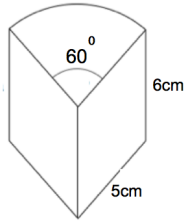

Simplify $\sqrt{80}$

Calculate the volume of the prism.

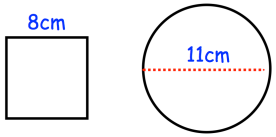

Will the square fit inside the circle without touching the circle?

Evaluate

$$\left(\frac{16}{25}\right)^{\frac{1}{2}}$$

Name: _____ 5-a-day Higher

3rd May

Corbettmaths

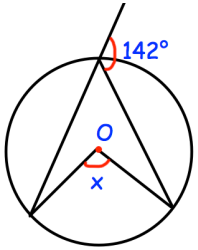

Find x

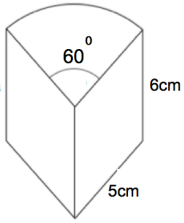

Simplify $\sqrt{80}$

Calculate the volume of the prism.

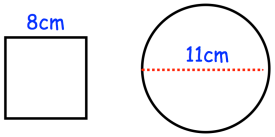

Will the square fit inside the circle without touching the circle?

Evaluate

$$\left(\frac{16}{25}\right)^{\frac{1}{2}}$$

© Corbettmaths 2016 www.corbettmaths.com