Name: _____ 5-a-day Higher

30th May

Corbettmaths

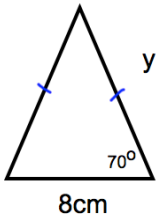

Simplify $4\sqrt{3} \times 2\sqrt{5}$

Calculate y

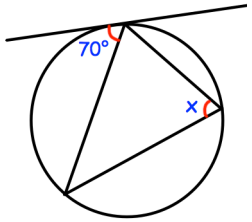

Write 0.125252525... as a fraction

Find x

A cone has a volume of $80cm^3$
The radius of the cone is 3cm.

Work out the height of the cone.

© Corbettmaths 2017

Name: _____ 5-a-day Higher

30th May

Corbettmaths

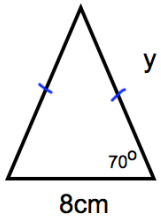

Simplify $4\sqrt{3} \times 2\sqrt{5}$

Calculate y

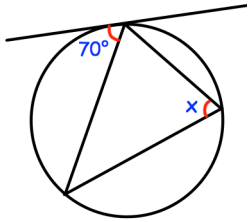

Write 0.125252525... as a fraction

Find x

A cone has a volume of $80cm^3$
The radius of the cone is 3cm.

Work out the height of the cone.

© Corbettmaths 2017

www.corbettmaths.com