Name: _____ 5-a-day Higher

4th May

Corbettmaths

Make v the subject

$$E = \frac{1}{2}mv^2$$

Simplify fully

√5 x √15

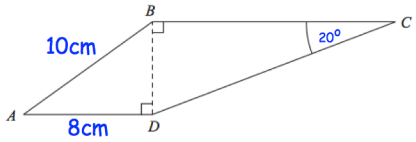

Find BC

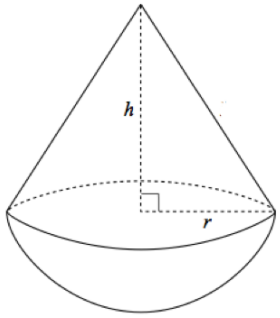

The diagram shows a solid made up of a cone and a hemisphere.

The radius of the cone is 3cm.
The height of the cone is 10cm.

Calculate the volume of the solid.

Name: _____ 5-a-day Higher

4th May

Corbettmaths

Make v the subject

$$E = \frac{1}{2}mv^2$$

Simplify fully

√5 x √15

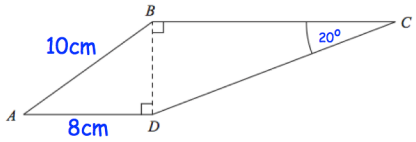

Find BC

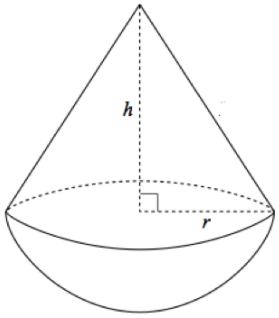

The diagram shows a solid made up of a cone and a hemisphere.

The radius of the cone is 3cm.
The height of the cone is 10cm.

Calculate the volume of the solid.

© Corbettmaths 2016 www.corbettmaths.com