Name: _____ 5-a-day Numeracy

21st May

Corbettmaths

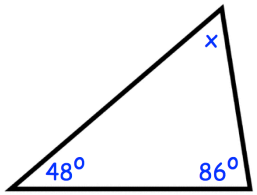

Write the value of the 5 in the number

589

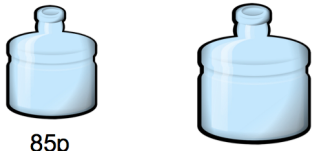

Work out the size of angle x

1 gallon 2 gallons

85p £1.72

Which is better value for money?

Draw a pair of parallel lines

Draw a pair of perpendicular lines

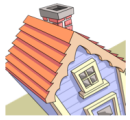

A brick costs 60p.
A house is made up of 15000 bricks.
Work out the total cost of the bricks.

Name: _____ 5-a-day Numeracy

21st May

Corbettmaths

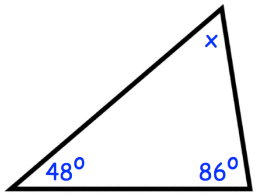

Write the value of the 5 in the number

589

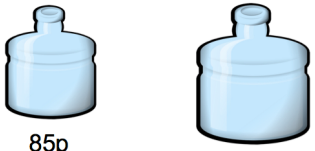

Work out the size of angle x

1 gallon 2 gallons

85p £1.72

Which is better value for money?

Draw a pair of parallel lines

Draw a pair of perpendicular lines

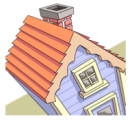

A brick costs 60p.
A house is made up of 15000 bricks.
Work out the total cost of the bricks.

© Corbettmaths 2015 www.corbettmaths.com