Name: _____ 5-a-day Numeracy

23rd May

Corbettmaths

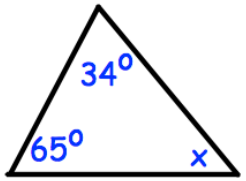

Find x

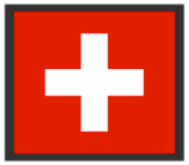

Draw all the lines of symmetry on the flag

Work out 192 x 7

Alan has 182 marbles
Jeremy has 16 less marbles than Alan.

How many marbles do they have altogether?

$\frac{5}{7}$ of £49

30% of 80

Name: _____ 5-a-day Numeracy

23rd May

Corbettmaths

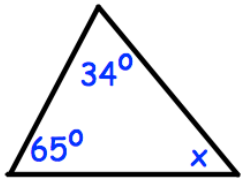

Find x

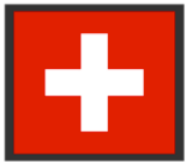

Draw all the lines of symmetry on the flag

Work out 192 x 7

Alan has 182 marbles
Jeremy has 16 less marbles than Alan.

How many marbles do they have altogether?

$\frac{5}{7}$ of £49

30% of 80

© Corbettmaths 2015 www.corbettmaths.com