Name: _____ 5-a-day Numeracy

30th May

Corbettmaths

Write 20,400,000 in words.

Work out 50% of 56

Work out 25% of 56

A carton of milk costs 78p

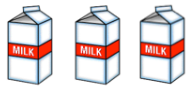

Find the cost of three cartons of milk

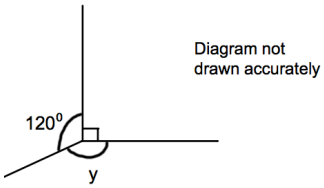

Find y

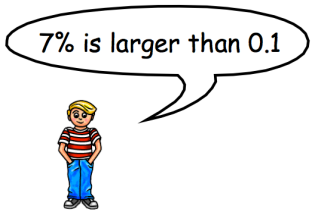

Explain why James is wrong.

© Corbettmaths 2015

Name: _____ 5-a-day Numeracy

30th May

Corbettmaths

Write 20,400,000 in words.

Work out 50% of 56

Work out 25% of 56

A carton of milk costs 78p

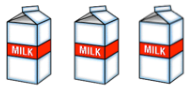

Find the cost of three cartons of milk

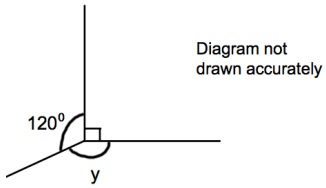

Find y

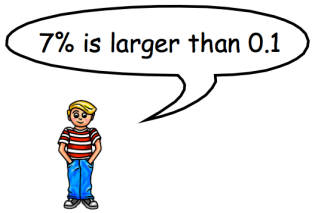

Explain why James is wrong.

© Corbettmaths 2015

www.corbettmaths.com