Name: _____ 5-a-day Higher

22nd November

Corbettmaths

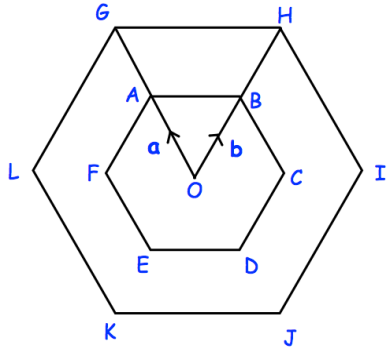

y is directly proportional to the square of x.
When y = 32, x = 4.

Find the value of y when x = 8.

ABCDEF and GHIJKL are regular hexagons with centre O.
GHIJKL is an enlargement of ABCDEF, with scale factor 2.

Write down a vector for $\overrightarrow{AB}$

Write down a vector for $\overrightarrow{FC}$

Factorise $9y^2 - 144$

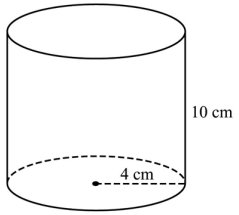

Calculate the surface area of the cylinder.

Name: _____ 5-a-day Higher

22nd November

Corbettmaths

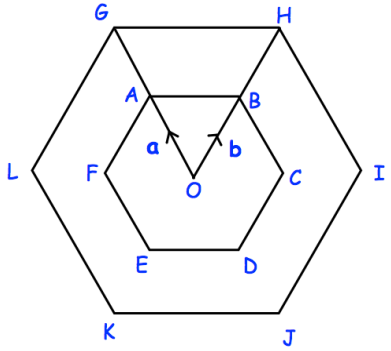

y is directly proportional to the square of x.
When y = 32, x = 4.

Find the value of y when x = 8.

ABCDEF and GHIJKL are regular hexagons with centre O.
GHIJKL is an enlargement of ABCDEF, with scale factor 2.

Write down a vector for $\overrightarrow{AB}$

Write down a vector for $\overrightarrow{FC}$

Factorise $9y^2 - 144$

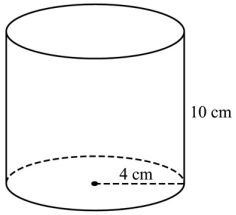

Calculate the surface area of the cylinder.

© Corbettmaths 2016 www.corbettmaths.com