Name: _____ 5-a-day Numeracy

13th November

Corbettmaths

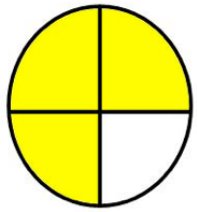

What fraction of the shape is shaded?

What percentage of the shape is shaded?

What number is halfway between 7 and 8?

What number is halfway between 1.4 and 1.5?

.....% of 60 = 30

.....% of 60 = 15

154 x 27

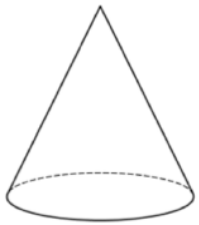

What is the mathematical name of this solid?

© Corbettmaths 2015

Name: _____ 5-a-day Numeracy

13th November

Corbettmaths

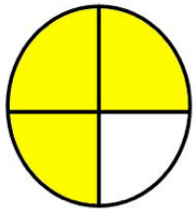

What fraction of the shape is shaded?

What percentage of the shape is shaded?

What number is halfway between 7 and 8?

What number is halfway between 1.4 and 1.5?

.....% of 60 = 30

.....% of 60 = 15

154 x 27

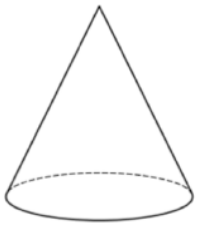

What is the mathematical name of this solid?

© Corbettmaths 2015