Name: _____ 5-a-day Numeracy

20th November

Corbettmaths

12 13 14 15 16 17 18

From the list:
Write down a prime number

From the list:
Write down a multiple of 8

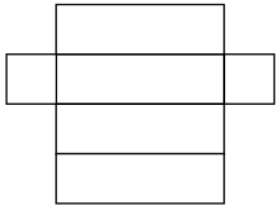

From the list:
the two numbers that have a sum of 34.

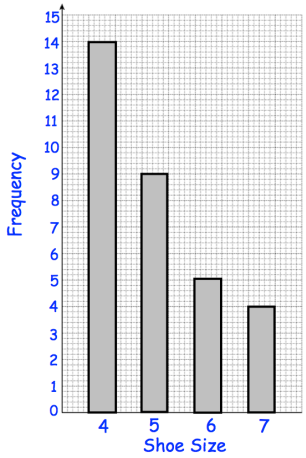

This is the net for which solid?

How many students had a size 5 shoe?

How many students were in the class?

Name: _____ 5-a-day Numeracy

20th November

Corbettmaths

12 13 14 15 16 17 18

From the list:
Write down a prime number

From the list:
Write down a multiple of 8

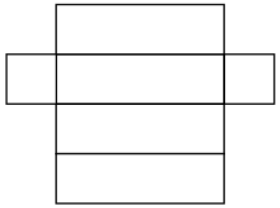

From the list:
the two numbers that have a sum of 34.

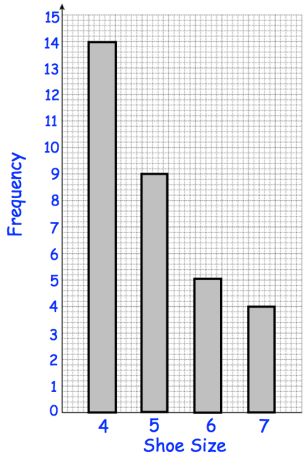

This is the net for which solid?

How many students had a size 5 shoe?

How many students were in the class?

© Corbettmaths 2015 www.corbettmaths.com