Name: _____ 5-a-day Higher Plus

19th October

Corbettmaths

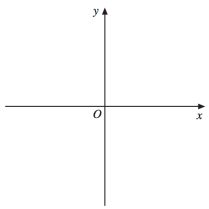

A circle has equation $x^2 + y^2 = 25$

Find the area of the circle

Sketch
$y = 3^x$

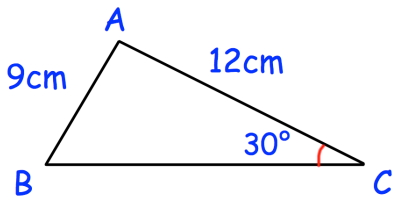

Find angle BAC

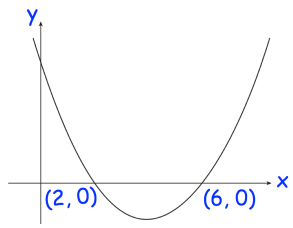

Shown is the curve with equation
$y = x^2 + ax + b$

Find a and b

Solve the simultaneous equations

$x^2 + 3xy = 10$
$x + 2y = 3$

Name: _____ 5-a-day Higher Plus

19th October

Corbettmaths

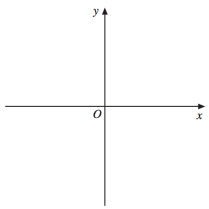

A circle has equation $x^2 + y^2 = 25$

Find the area of the circle

Sketch
$y = 3^x$

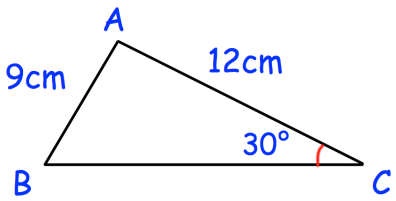

Find angle BAC

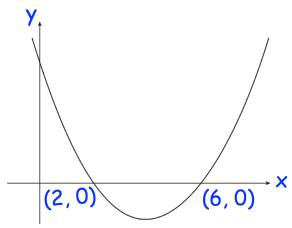

Shown is the curve with equation
$y = x^2 + ax + b$

Find a and b

Solve the simultaneous equations

$x^2 + 3xy = 10$
$x + 2y = 3$

© Corbettmaths 2016 www.corbettmaths.com