Name: _____ 5-a-day Higher

22nd October

Corbettmaths

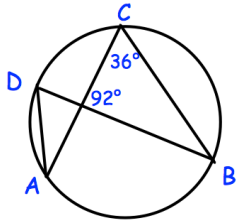

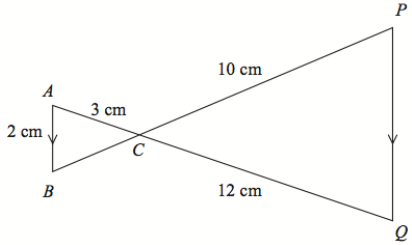

Find the size of angles:
CBD

ADB

Find PQ

Find BC.

Calculate the distance between
(9, 5) and (2, –19)

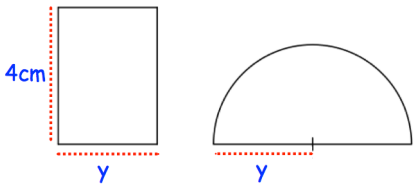

The perimeters are equal.

Find y.

Name: _____ 5-a-day Higher

22nd October

Corbettmaths

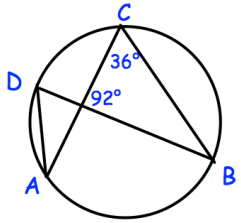

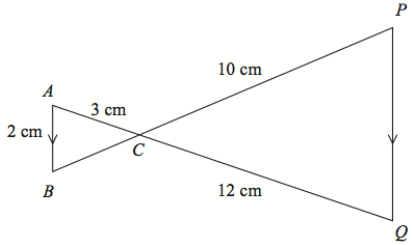

Find the size of angles:
CBD

ADB

Find PQ

Find BC.

Calculate the distance between
(9, 5) and (2, –19)

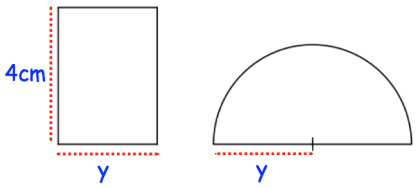

The perimeters are equal.

Find y.

© Corbettmaths 2016 www.corbettmaths.com