Name: _____ 5-a-day Higher Plus

20th April

Corbettmaths

Find the area of the triangle ABC

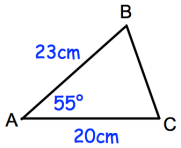

Expand $(5 - \sqrt{3})^2$ giving your answer in form $a + b\sqrt{3}$

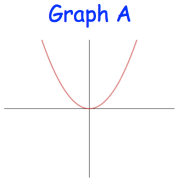

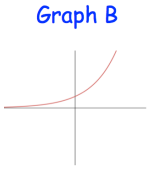

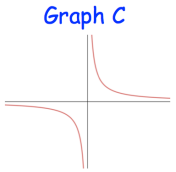

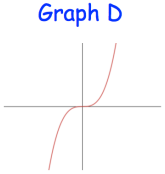

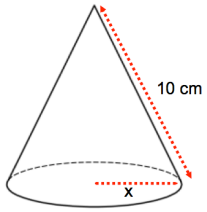

$y = x^2$ is graph **A**

$y = x^3$ is graph .....

$y = 2^x$ is graph .....

$y = \frac{1}{x}$ is graph .....

The total surface area of the cone is 39π cm²
Find the length of the radius.

© Corbettmaths 2017

Name: _____ 5-a-day Higher Plus

20th April

Corbettmaths

Find the area of the triangle ABC

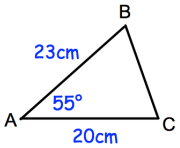

Expand $(5 - \sqrt{3})^2$ giving your answer in form $a + b\sqrt{3}$

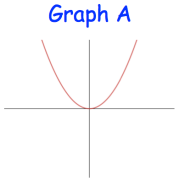

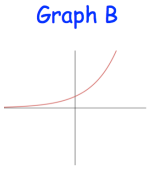

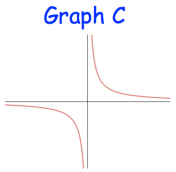

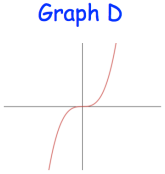

$y = x^2$ is graph **A**

$y = x^3$ is graph .....

$y = 2^x$ is graph .....

$y = \frac{1}{x}$ is graph .....

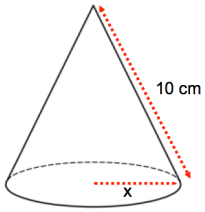

The total surface area of the cone is 39π cm²
Find the length of the radius.

© Corbettmaths 2017 www.corbettmaths.com