Name: _____ 5-a-day Foundation Plus

20th August

Corbettmaths

Use approximations to estimate the value of

$$\frac{4.12 \times 1.89}{0.21}$$

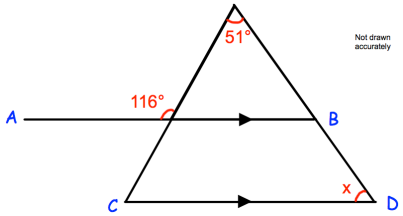

In the diagram, AB is parallel to CD. Work out the size of angle x.

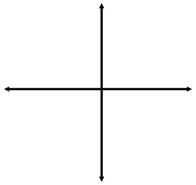

Sketch $y = x^3$

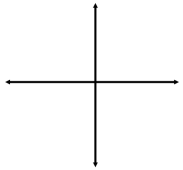

Sketch $y = \frac{1}{x}$ where $x \neq 0$

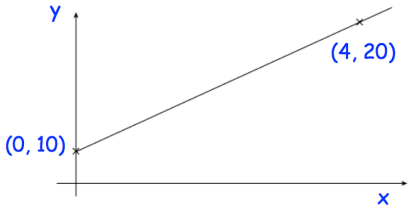

Find the equation of this line

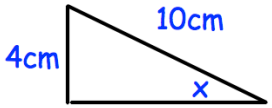

Shown is a right angled triangle.

Find angle x.

© Corbettmaths 2015

Name: _____ 5-a-day Foundation Plus

20th August

Corbettmaths

Use approximations to estimate the value of

$$\frac{4.12 \times 1.89}{0.21}$$

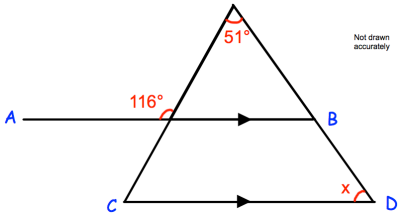

In the diagram, AB is parallel to CD. Work out the size of angle x.

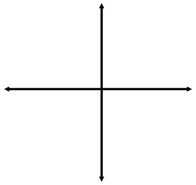

Sketch $y = x^3$

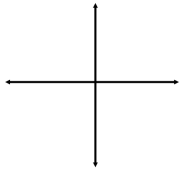

Sketch $y = \frac{1}{x}$ where $x \neq 0$

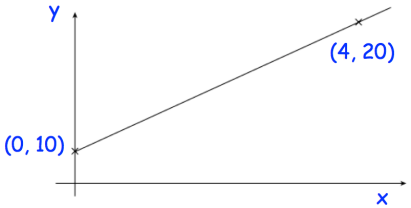

Find the equation of this line

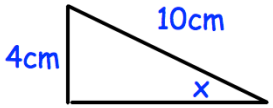

Shown is a right angled triangle.

Find angle x.

© Corbettmaths 2015

www.corbettmaths.com