Name: _____ 5-a-day Foundation Plus

23rd August

Corbettmaths

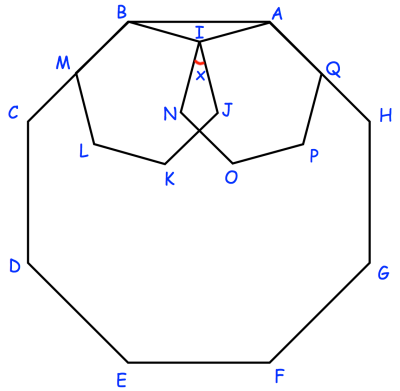

Martin says 'There is a 30% chance of rain today.'

Tim says 'That means there is a 70% chance of it being sunny today.' Explain why Tim is not correct.

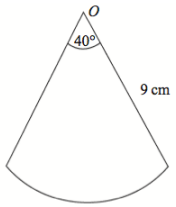

ABCDEFGH is a regular octagon AQPONI and BIJKLM are congruent regular hexagons.

Find the size of the angle labelled x.

Calculate the area of this sector.

$$\frac{1}{5} \div 2\frac{3}{4}$$

Name: _____ 5-a-day Foundation Plus

23rd August

Corbettmaths

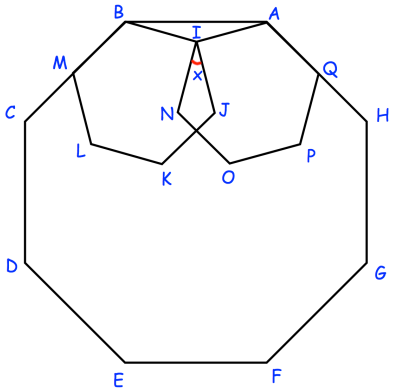

Martin says 'There is a 30% chance of rain today.'

Tim says 'That means there is a 70% chance of it being sunny today.' Explain why Tim is not correct.

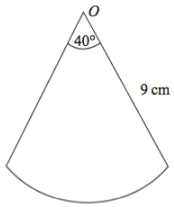

ABCDEFGH is a regular octagon AQPONI and BIJKLM are congruent regular hexagons.

Find the size of the angle labelled x.

Calculate the area of this sector.

$$\frac{1}{5} \div 2\frac{3}{4}$$

© Corbettmaths 2015 www.corbettmaths.com