Name: _____ 5-a-day Foundation

15th August

Corbettmaths

100 people play a game that costs £1. The probability of winning is 0.1 The prize is £4.	Calculate how much profit the game makes.
4kg of tomatoes is £4.80 How much does 3kg cost?	
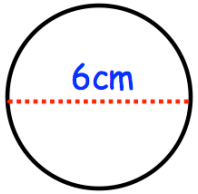	Calculate the circumference of this circle, to one decimal place.
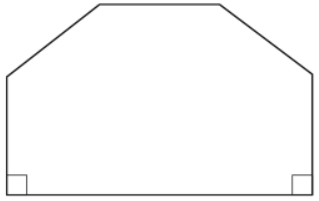	The front of a house is in the shape of a hexagon with two right angles. The other four angles are all the same size. Calculate the size of one of these angles.
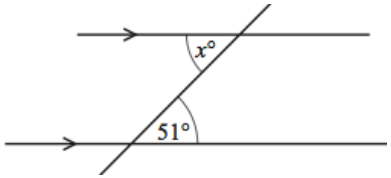	Find x Reason

© Corbettmaths 2015

Name: _____ 5-a-day Foundation

15th August

Corbettmaths

100 people play a game that costs £1. The probability of winning is 0.1 The prize is £4.	Calculate how much profit the game makes.
4kg of tomatoes is £4.80 How much does 3kg cost?	
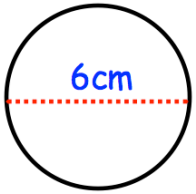	Calculate the circumference of this circle, to one decimal place.
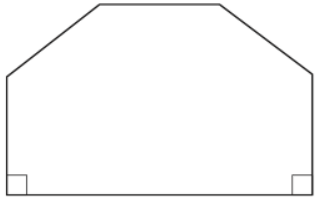	The front of a house is in the shape of a hexagon with two right angles. The other four angles are all the same size. Calculate the size of one of these angles.
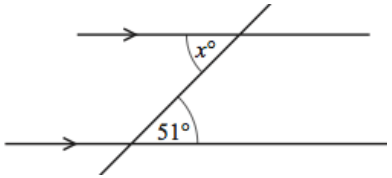	Find x Reason

© Corbettmaths 2015 www.corbettmaths.com