Name: _____ 5-a-day Foundation

16th August

Corbettmaths

A class has 30 students and 21 are girls. Find the ratio of boys to girls in its simplest form.

Simplify

3a + 3a + 3a

Simplify

4a + 8c + 2a + 2c

The nth term of a sequence is

4n + 3

Work out the first 5 terms

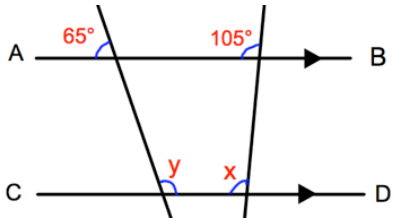

Find x

Find y

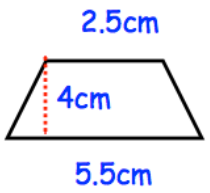

Calculate the area of the trapezium

© Corbettmaths 2015

Name: _____ 5-a-day Foundation

16th August

Corbettmaths

A class has 30 students and 21 are girls. Find the ratio of boys to girls in its simplest form.

Simplify

3a + 3a + 3a

Simplify

4a + 8c + 2a + 2c

The nth term of a sequence is

4n + 3

Work out the first 5 terms

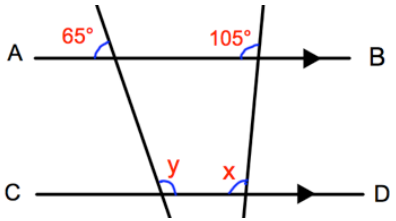

Find x

Find y

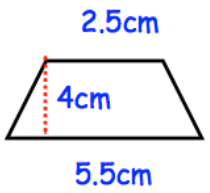

Calculate the area of the trapezium

© Corbettmaths 2015

www.corbettmaths.com