Name: _____ 5-a-day Foundation

**23rd August**

Corbettmaths

Write 0.4 as a fraction in its simplest form.

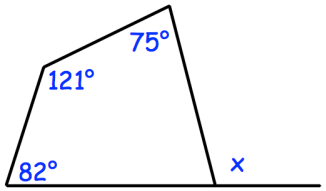


Find x

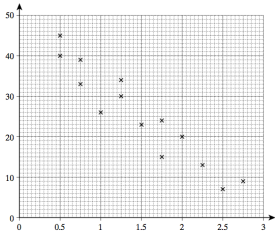

What type of correlation is shown?

Henry buys a car that costs £8000.

He pays a 20% deposit and pays the rest of the money over 20 monthly payments.

How much is each payment?

Make g the subject

$a = \sqrt{g}$



Name: _____ 5-a-day Foundation

**23rd August**

Corbettmaths

Write 0.4 as a fraction in its simplest form.

Find x

What type of correlation is shown?

Henry buys a car that costs £8000.

He pays a 20% deposit and pays the rest of the money over 20 monthly payments.

How much is each payment?

Make g the subject

$a = \sqrt{g}$

© Corbettmaths 2017 www.corbettmaths.com