Name: _____ 5-a-day Higher Plus

25th August

Corbettmaths

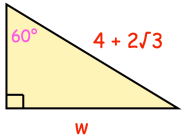

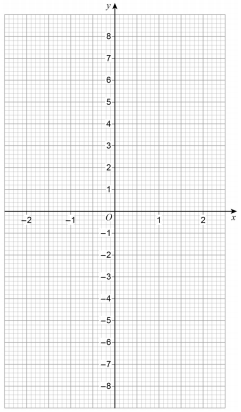

Find the exact length of the side labelled w

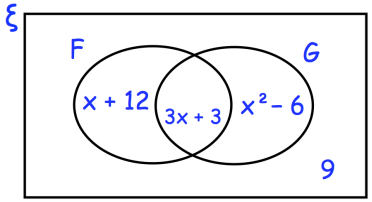

$$f(x) = \frac{x+1}{3}$$

Draw

$$y = f^{-1}(x)$$

The Venn diagram shows information about the languages studied by 50 students.

ξ = 50 students
F = studies French
G = studies German

Find how many students study both languages

A student is chosen at random.
They study German.
Work out the probability they also study French

Name: _____ 5-a-day Higher Plus

25th August

Corbettmaths

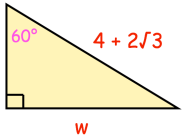

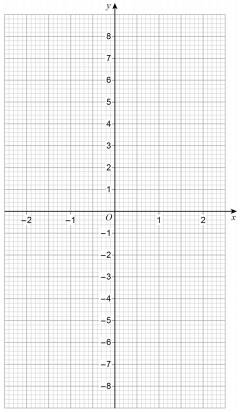

Find the exact length of the side labelled w

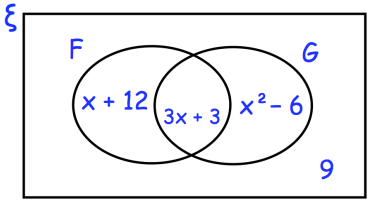

$$f(x) = \frac{x+1}{3}$$

Draw

$$y = f^{-1}(x)$$

The Venn diagram shows information about the languages studied by 50 students.

ξ = 50 students
F = studies French
G = studies German

Find how many students study both languages

A student is chosen at random.
They study German.
Work out the probability they also study French

© Corbettmaths 2017 www.corbettmaths.com