Name: _____ 5-a-day Higher

4th August

Corbettmaths

Simplify $\sqrt{56} \div \sqrt{7}$

m is an irrational number such that

$3 < m < 4$

Write down a possible value of m

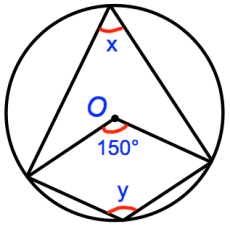

Find x and y

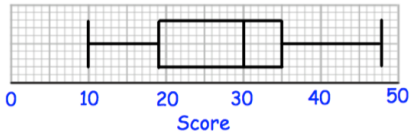

Find the interquartile range.

What percentage of people scored under 35 marks?

Two people are selected at random.

What is the probability both scored under 35 marks.

© Corbettmaths 2016

Name: _____ 5-a-day Higher

4th August

Corbettmaths

Simplify $\sqrt{56} \div \sqrt{7}$

m is an irrational number such that

$3 < m < 4$

Write down a possible value of m

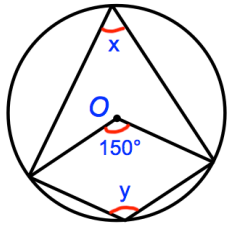

Find x and y

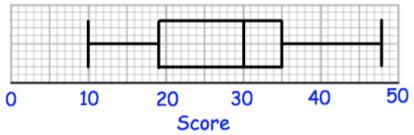

Find the interquartile range.

What percentage of people scored under 35 marks?

Two people are selected at random.

What is the probability both scored under 35 marks.

© Corbettmaths 2016

www.corbettmaths.com