Name: _____ 5-a-day Higher

7th August

Corbettmaths

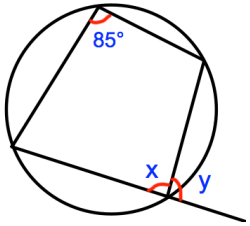

Simplify $\sqrt{1000}$

Find x and y

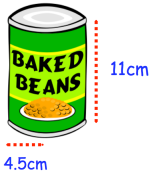

A can of baked beans has a paper label wrapped around the outside.
The can has a height of 11cm and radius of 4.5cm.
The label covers the entire height of the can.
The label has a 1cm overlap vertically so that it can be stuck together
Calculate the area of the label.

Solve $3x^2 - 7x + 4 = 0$

Name: _____ 5-a-day Higher

7th August

Corbettmaths

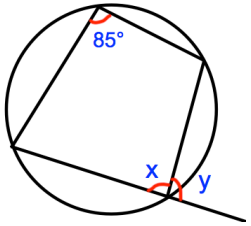

Simplify $\sqrt{1000}$

Find x and y

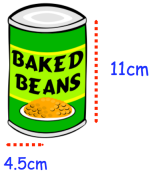

A can of baked beans has a paper label wrapped around the outside.
The can has a height of 11cm and radius of 4.5cm.
The label covers the entire height of the can.
The label has a 1cm overlap vertically so that it can be stuck together
Calculate the area of the label.

Solve $3x^2 - 7x + 4 = 0$

© Corbettmaths 2017 www.corbettmaths.com