Name: _____ 5-a-day Numeracy

1st August

Corbettmaths

1000 - 15 + 20 - 15	
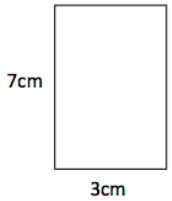	Calculate the area of this rectangle. State your units.
Matt catches the 6:53 train from Bristol to Taunton. He arrives in Taunton at 8:22. How long was his journey?	_____ hours _____ mins
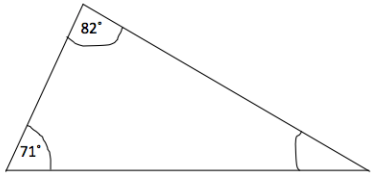	Calculate the missing angle
There are 24 children in Alice's class. Five eighths of the class have school dinners. How many children have school dinners?	

© Corbettmaths 2015

Name: _____ 5-a-day Numeracy

1st August

Corbettmaths

1000 - 15 + 20 - 15	
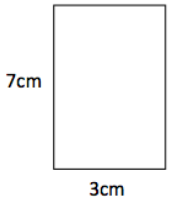	Calculate the area of this rectangle. State your units.
Matt catches the 6:53 train from Bristol to Taunton. He arrives in Taunton at 8:22. How long was his journey?	_____ hours _____ mins
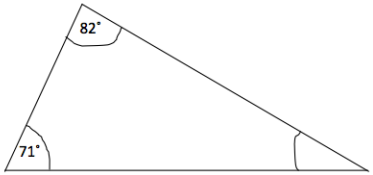	Calculate the missing angle
There are 24 children in Alice's class. Five eighths of the class have school dinners. How many children have school dinners?	

© Corbettmaths 2015 www.corbettmaths.com