Name: _____ 5-a-day Numeracy

14th August

Corbettmaths

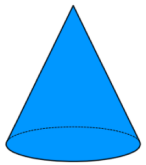 Name this solid	Sketch a cube
List the first 5 square numbers	List the first 5 cube numbers
A red apple cost 27p A green apple cost 28p Mary wants buys two red apples and two green apples. She has £1. Is that enough?	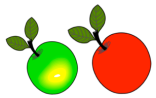
Draw a shape with one line of symmetry.	
Find the product of 277 and 52	

© Corbettmaths 2015

Name: _____ 5-a-day Numeracy

14th August

Corbettmaths

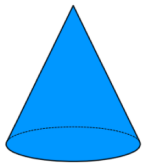 Name this solid	Sketch a cube
List the first 5 square numbers	List the first 5 cube numbers
A red apple cost 27p A green apple cost 28p Mary wants buys two red apples and two green apples. She has £1. Is that enough?	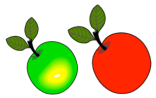
Draw a shape with one line of symmetry.	
Find the product of 277 and 52	

© Corbettmaths 2015 www.corbettmaths.com