Name: _____ 5-a-day Numeracy

17th August

Corbettmaths

Write 23,050 in words	Write twenty thousand and one in figures
Fill in the gaps in these number patterns: 37 32 27	1 4 9 ....
Express 50p as a fraction of £3 Give your answer in its simplest form.	
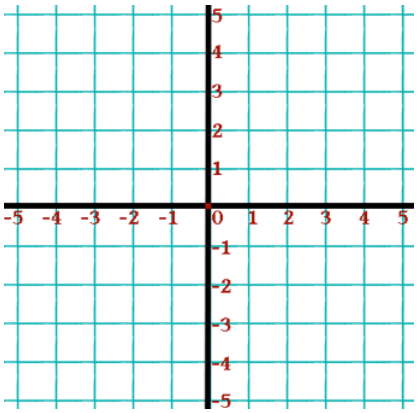	Plot these coordinates A(-3, -1) B(4, -1) C(-2, 3) D(5, 3)
	Name the shape ABCD

© Corbettmaths 2015

Name: _____ 5-a-day Numeracy

17th August

Corbettmaths

Write 23,050 in words	Write twenty thousand and one in figures
Fill in the gaps in these number patterns: 37 32 27	1 4 9 ....
Express 50p as a fraction of £3 Give your answer in its simplest form.	
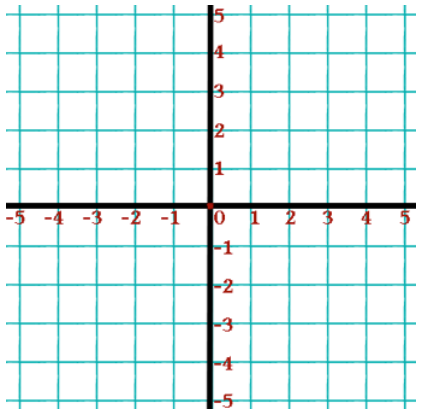	Plot these coordinates A(-3, -1) B(4, -1) C(-2, 3) D(5, 3)
	Name the shape ABCD

© Corbettmaths 2015

www.corbettmaths.com