Name: _____ 5-a-day Numeracy

22nd August

Corbettmaths

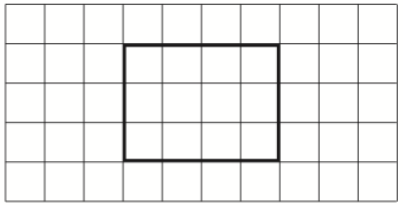

Shade 25% of the rectangle

Simplify fully

$$\frac{30}{40}$$

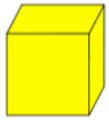

Sketch the net of a cube

List the square numbers between 20 and 70

List the prime numbers under 20.

Martin sells 12 books of raffle tickets
There are 10 tickets in each book.

How many tickets does he sell?

Each ticket costs 30p

How much money does he receive?

© Corbettmaths 2015

Name: _____ 5-a-day Numeracy

22nd August

Corbettmaths

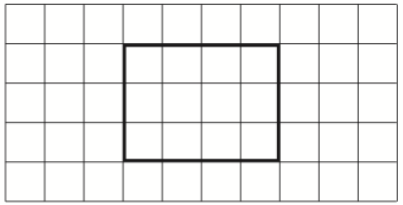

Shade 25% of the rectangle

Simplify fully

$$\frac{30}{40}$$

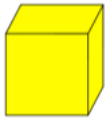

Sketch the net of a cube

List the square numbers between 20 and 70

List the prime numbers under 20.

Martin sells 12 books of raffle tickets
There are 10 tickets in each book.

How many tickets does he sell?

Each ticket costs 30p

How much money does he receive?

© Corbettmaths 2015

www.corbettmaths.com