Name: _____ 5-a-day Foundation Plus

6th July

Corbettmaths

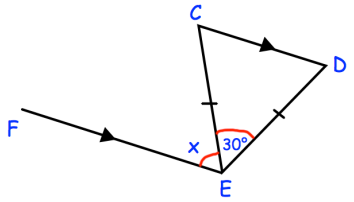

$4\frac{1}{4} - 2\frac{5}{7}$

Triangle CDE is isosceles.
CD is parallel to FE.
Angle CED = 30°
Work out the size of angle x.

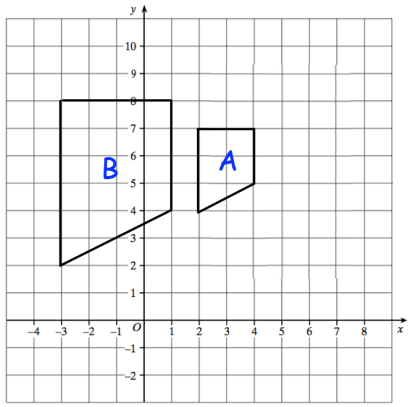

Describe fully the single transformation that maps shape A onto shape B.

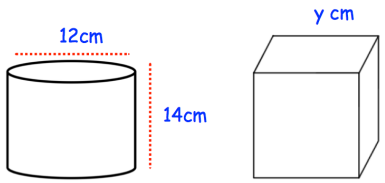

A cube has side length y cm.
The volume of the cylinder is double the volume of the cube.
Find y

© Corbettmaths 2015

Name: _____ 5-a-day Foundation Plus

6th July

Corbettmaths

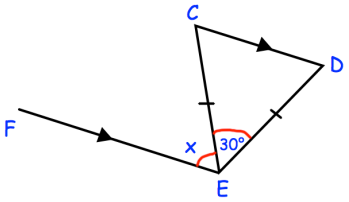

$4\frac{1}{4} - 2\frac{5}{7}$

Triangle CDE is isosceles.
CD is parallel to FE.
Angle CED = 30°
Work out the size of angle x.

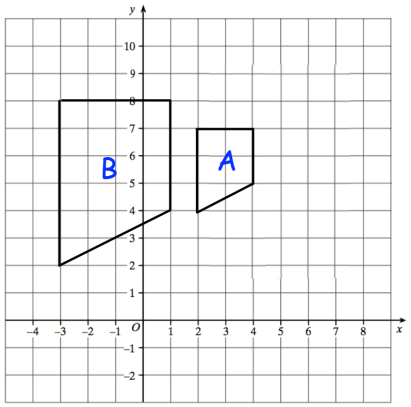

Describe fully the single transformation that maps shape A onto shape B.

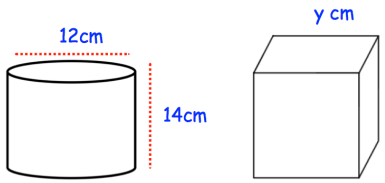

A cube has side length y cm.
The volume of the cylinder is double the volume of the cube.
Find y

© Corbettmaths 2015