Name: _____ 5-a-day Higher Plus

1st July

Corbettmaths

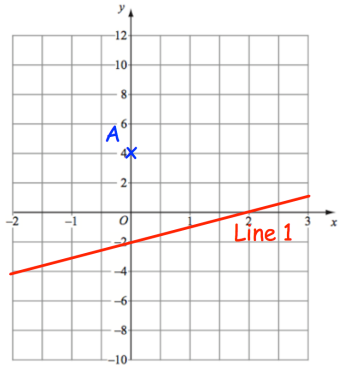

Arrange the following in order, smallest first

$25^{-\frac{1}{2}}$ $\left(\frac{2}{3}\right)^{-2}$ $0.\dot{1}$

Write down the equation of the line perpendicular to Line 1 and passing through A.

Find the shortest distance between Line 1 and A.

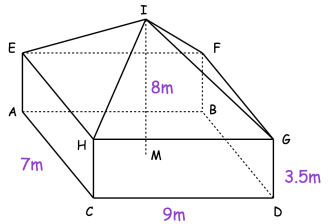

The diagram shows a cuboid and a pyramid.
The apex I is directly above the centre M, of ABCD.

Calculate the angle between EHI and ACEH

Name: _____ 5-a-day Higher Plus

1st July

Corbettmaths

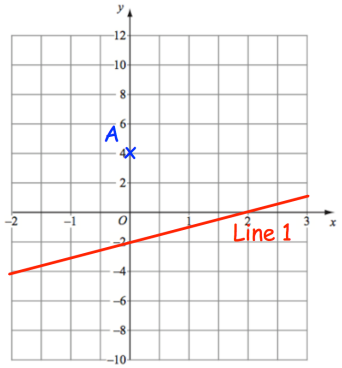

Arrange the following in order, smallest first

$25^{-\frac{1}{2}}$ $\left(\frac{2}{3}\right)^{-2}$ $0.\dot{1}$

Write down the equation of the line perpendicular to Line 1 and passing through A.

Find the shortest distance between Line 1 and A.

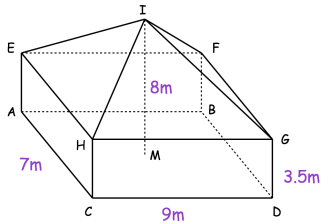

The diagram shows a cuboid and a pyramid.
The apex I is directly above the centre M, of ABCD.

Calculate the angle between EHI and ACEH

© Corbettmaths 2017 www.corbettmaths.com